Want a tutor to help you ace this exam? www.teachme2.co.za/matric

basic education

Department:
Basic Education
REPUBLIC OF SOUTH AFRICA

NATIONAL SENIOR CERTIFICATE

GRADE 12

MATHEMATICS P1

NOVEMBER 2016

MARKS: 150

TIME: 3 hours

This question paper consists of 9 pages and 1 information sheet.

Copyright reserved

Want a tutor to help you ace this exam? www.teachme2.co.za/matric

INSTRUCTIONS AND INFORMATION

Read the following instructions carefully before answering the questions.

1. This question paper consists of 12 questions.
2. Answer ALL the questions.
3. Number the answers correctly according to the numbering system used in this question paper.
4. Clearly show ALL calculations, diagrams, graphs, et cetera that you have used in determining your answers.
5. Answers only will not necessarily be awarded full marks.
6. You may use an approved scientific calculator (non-programmable and non-graphical), unless stated otherwise.
7. If necessary, round off answers to TWO decimal places, unless stated otherwise.
8. Diagrams are NOT necessarily drawn to scale.
9. An information sheet with formulae is included at the end of the question paper.
10. Write neatly and legibly.

Want a tutor to help you ace this exam? www.teachme2.co.za/matric

QUESTION 1

1.1 Solve for x:

1.1.1 $x(x-7)=0$ (2)

1.1.2 $x^2-6x+2=0$ (correct to TWO decimal places) (3)

1.1.3 $\sqrt{x-1}+1=x$ (5)

1.1.4 $3^{x+3}-3^{x+2}=486$ (4)

1.2 Given: $f(x)=x^2+3x-4$

1.2.1 Solve for x if $f(x)=0$ (2)

1.2.2 Solve for x if $f(x)<0$ (2)

1.2.3 Determine the values of x for which $f'(x) \geq 0$ (2)

1.3 Solve for x and y: $x=2y$ and $x^2-5xy=-24$ (4)

[24]

QUESTION 2

Given the finite arithmetic sequence: 5 ; 1 ; –3 ; ... ; –83 ; –87

2.1 Write down the fourth term (T_4) of the sequence. (1)

2.2 Calculate the number of terms in the sequence. (3)

2.3 Calculate the sum of all the negative numbers in the sequence. (3)

2.4 Consider the sequence: 5 ; 1 ; –3 ; ... ; –83 ; –87 ; ... ; –4 187
Determine the number of terms in this sequence that will be exactly divisible by 5. (4)

[11]

Want a tutor to help you ace this exam? www.teachme2.co.za/matric

QUESTION 3

3.1 The first four terms of a quadratic number pattern are $-1\ ;\ x\ ;\ 3\ ;\ x+8$

3.1.1 Calculate the value(s) of x. (4)

3.1.2 If $x = 0$, determine the position of the first term in the quadratic number pattern for which the sum of the first n first differences will be greater than 250. (4)

3.

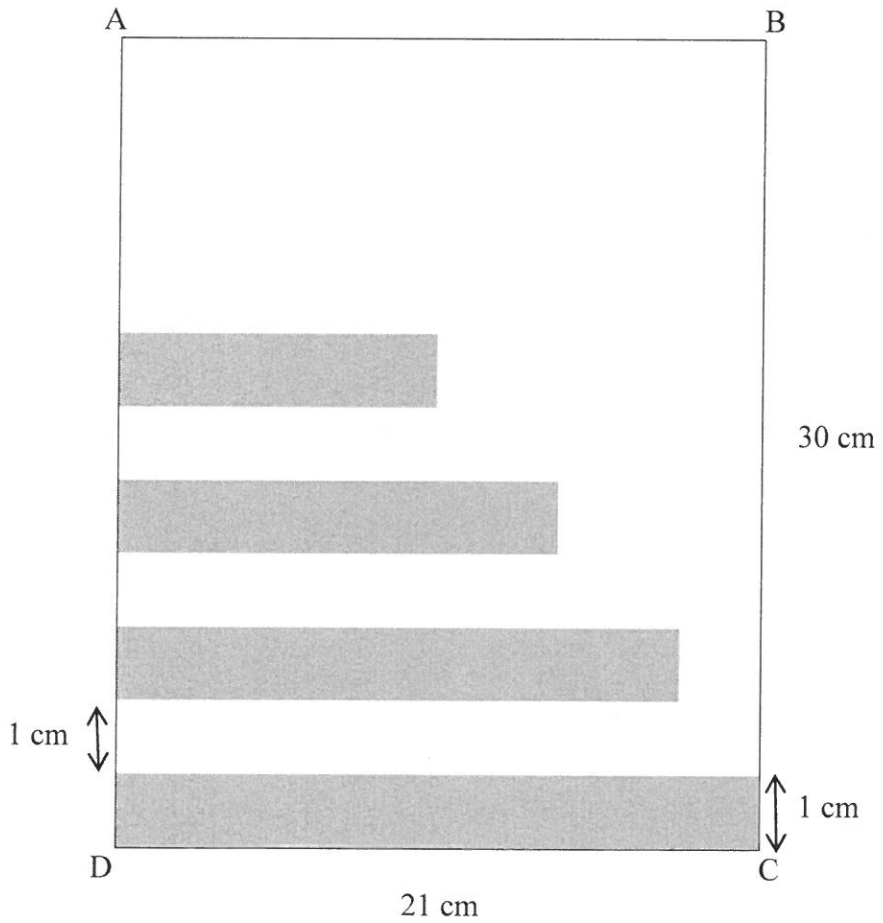

2 Rectangles of width 1 cm are drawn from the edge of a sheet of paper that is 30 cm long such that there is a 1 cm gap between one rectangle and the next. The length of the first rectangle is 21 cm and the length of each successive rectangle is 85% of the length of the previous rectangle until there are rectangles drawn along the entire length of AD. Each rectangle is coloured grey.

3.2.1 Calculate the length of the 10th rectangle. (3)

3.2.2 Calculate the percentage of the paper that is coloured grey. (4)

[15]

Want a tutor to help you ace this exam? www.teachme2.co.za/matric

QUESTION 4

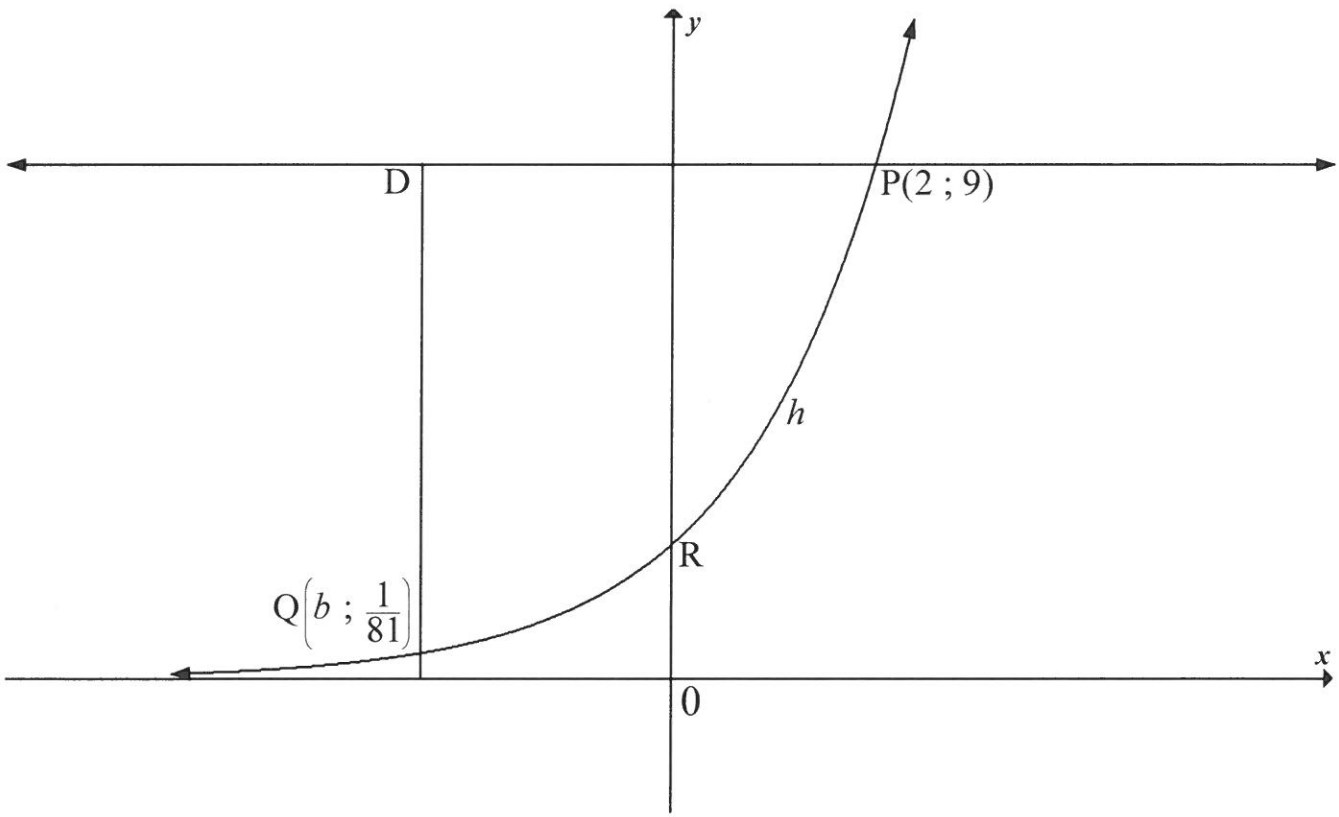

Sketched below is the graph of $h(x) = a^x$, $a > 0$. R is the y-intercept of h.

The points P(2 ; 9) and $Q\left(b\,;\,\frac{1}{81}\right)$ lie on h.

4.1 Write down the equation of the asymptote of h. (1)

4.2 Determine the coordinates of R. (1)

4.3 Calculate the value of a. (2)

4.4 D is a point such that DQ || y-axis and DP || x-axis. Calculate the length of DP. (4)

4.5 Determine the values of k for which the equation $h(x+2)+k=0$ will have a root that is less than -6. (3)

[11]

Want a tutor to help you ace this exam? www.teachme2.co.za/matric

QUESTION 5

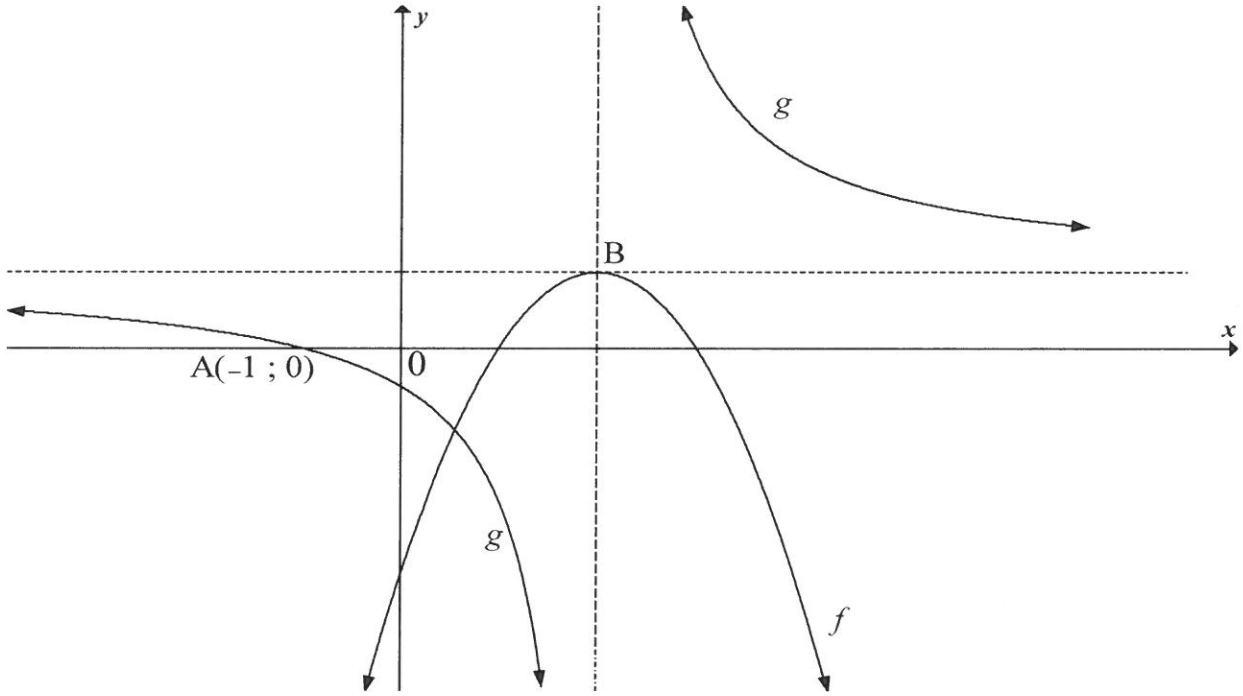

Sketched below is the parabola f, with equation $f(x) = -x^2 + 4x - 3$ and a hyperbola g, with equation $(x - p)(y + t) = 3$.

- B, the turning point of f, lies at the point of intersection of the asymptotes of g.
- A$(-1\,;0)$ is the x-intercept of g.

5.1 Show that the coordinates of B are $(2\,;1)$ (2)

5.2 Write down the range of f. (1)

5.3 For which value(s) of x will $g(x) \geq 0$? (2)

5.4 Determine the equation of the vertical asymptote of the graph of h if $h(x) = g(x+4)$ (1)

5.5 Determine the values of p and t. (4)

5.6 Write down the values of x for which $f(x).g'(x) \geq 0$ (4)
[14]

Want a tutor to help you ace this exam? www.teachme2.co.za/matric

QUESTION 6

Given: $f(x) = -x + 3$ and $g(x) = \log_2 x$

6.1 On the same set of axes, sketch the graphs of f and g, clearly showing ALL intercepts with the axes. (4)

6.2 Write down the equation of $g^{-1}(x)$, the inverse of g, in the form $y = \ldots$ (2)

6.3 Explain how you will use QUESTION 6.1 and/or QUESTION 6.2 to solve the equation $\log_2(3 - x) = x$. (3)

6.4 Write down the solution to $\log_2(3 - x) = x$. (1)

[10]

QUESTION 7

On 1 June 2016 a bank granted Thabiso a loan of R250 000 at an interest rate of 15% p.a. compounded monthly, to buy a car. Thabiso agreed to repay the loan in monthly instalments commencing on 1 July 2016 and ending 4 years later on 1 June 2020. However, Thabiso was unable to make the first two instalments and only commenced with the monthly instalments on 1 September 2016.

7.1 Calculate the amount Thabiso owed the bank on 1 August 2016, a month before he paid his first monthly instalment. (2)

7.2 Having paid the first monthly instalment on 1 September 2016, Thabiso will still pay his last monthly instalment on 1 June 2020. Calculate his monthly instalment. (4)

7.3 If Thabiso paid R9 000 as his monthly instalment starting on 1 September 2016, how many months sooner will he repay the loan? (5)

7.4 If Thabiso paid R9 000 as a monthly instalment starting on 1 September 2016, calculate the final instalment to repay the loan. (4)

[15]

Want a tutor to help you ace this exam? www.teachme2.co.za/matric

QUESTION 8

8.1 Determine $f'(x)$ from first principles if $f(x) = 3x^2$ (5)

8.2 John determines $g'(a)$, the derivative of a certain function g at $x = a$, and arrives at the answer: $\lim_{h \to 0} \frac{\sqrt{4+h} - 2}{h}$

Write down the equation of g and the value of a. (2)

8.3 Determine $\frac{dy}{dx}$ if $y = \sqrt{x^3} - \frac{5}{x^3}$ (4)

8.4 $g(x) = -8x + 20$ is a tangent to $f(x) = x^3 + ax^2 + bx + 18$ at $x = 1$. Calculate the values of a and b. (5)

[16]

QUESTION 9

For a certain function f, the first derivative is given as $f'(x) = 3x^2 + 8x - 3$

9.1 Calculate the x-coordinates of the stationary points of f. (3)

9.2 For which values of x is f concave down? (3)

9.3 Determine the values of x for which f is strictly increasing. (2)

9.4 If it is further given that $f(x) = ax^3 + bx^2 + cx + d$ and $f(0) = -18$, determine the equation of f. (5)

[13]

QUESTION 10

The number of molecules of a certain drug in the bloodstream t hours after it has been taken is represented by the equation $M(t) = -t^3 + 3t^2 + 72t$, $0 < t < 10$.

10.1 Determine the number of molecules of the drug in the bloodstream 3 hours after the drug was taken. (2)

10.2 Determine the rate at which the number of molecules of the drug in the bloodstream is changing at exactly 2 hours after the drug was taken. (3)

10.3 How many hours after taking the drug will the rate at which the number of molecules of the drug in the bloodstream is changing, be a maximum? (3)

[8]

Copyright reserved

Want a tutor to help you ace this exam? www.teachme2.co.za/matric

QUESTION 11

A survey was conducted among 100 boys and 60 girls to determine how many of them watched TV in the period during which examinations were written. Their responses are shown in the partially completed table below.

	WATCHED TV DURING EXAMINATIONS	DID NOT WATCH TV DURING EXAMINATIONS	TOTALS
Male	80	a	
Female	48	12	
Totals	b	32	160

11.1 Calculate the values of a and b. (2)

11.2 Are the events 'being a male' and 'did not watch TV during examinations' mutually exclusive? Give a reason for your answer. (2)

11.3 If a learner who participated in this survey is chosen at random, what is the probability that the learner:

11.3.1 Watched TV in the period during which the examinations were written? (2)

11.3.2 Is not a male and did not watch TV in the period during which examinations were written? (2)

[8]

QUESTION 12

The digits 1 to 7 are used to create a four-digit code to enter a locked room. How many different codes are possible if the digits may not be repeated and the code must be an even number bigger than 5 000? **[5]**

TOTAL: 150

Copyright reserved

Want a tutor to help you ace this exam? www.teachme2.co.za/matric

INFORMATION SHEET

$$x = \frac{-b \pm \sqrt{b^2 - 4ac}}{2a}$$

$A = P(1+ni)$ $\quad A = P(1-ni)$ $\quad A = P(1-i)^n$ $\quad A = P(1+i)^n$

$T_n = a + (n-1)d$ $\quad S_n = \frac{n}{2}\left[2a + (n-1)d\right]$

$T_n = ar^{n-1}$ $\quad S_n = \frac{a\left(r^n - 1\right)}{r-1}$; $r \neq 1$ $\quad S_\infty = \frac{a}{1-r}$; $-1 < r < 1$

$F = \frac{x\left[(1+i)^n - 1\right]}{i}$ $\quad P = \frac{x\left[1 - (1+i)^{-n}\right]}{i}$

$$f'(x) = \lim_{h \to 0} \frac{f(x+h) - f(x)}{h}$$

$d = \sqrt{(x_2 - x_1)^2 + (y_2 - y_1)^2}$ $\quad M\left(\frac{x_1 + x_2}{2} ; \frac{y_1 + y_2}{2}\right)$

$y = mx + c$ $\quad y - y_1 = m(x - x_1)$ $\quad m = \frac{y_2 - y_1}{x_2 - x_1}$ $\quad m = \tan\theta$

$(x-a)^2 + (y-b)^2 = r^2$

In ΔABC: $\frac{a}{\sin A} = \frac{b}{\sin B} = \frac{c}{\sin C}$

$a^2 = b^2 + c^2 - 2bc.\cos A$

$area\ \Delta ABC = \frac{1}{2}ab.\sin C$

$\sin(\alpha + \beta) = \sin\alpha.\cos\beta + \cos\alpha.\sin\beta$ $\quad \sin(\alpha - \beta) = \sin\alpha.\cos\beta - \cos\alpha.\sin\beta$

$\cos(\alpha + \beta) = \cos\alpha.\cos\beta - \sin\alpha.\sin\beta$ $\quad \cos(\alpha - \beta) = \cos\alpha.\cos\beta + \sin\alpha.\sin\beta$

$\cos 2\alpha = \begin{cases} \cos^2\alpha - \sin^2\alpha \\ 1 - 2\sin^2\alpha \\ 2\cos^2\alpha - 1 \end{cases}$ $\quad \sin 2\alpha = 2\sin\alpha.\cos\alpha$

$\bar{x} = \frac{\sum x}{n}$ $\quad \sigma^2 = \frac{\sum_{i=1}^{n}(x_i - \bar{x})^2}{n}$

$P(A) = \frac{n(A)}{n(S)}$ $\quad P(A \text{ or } B) = P(A) + P(B) - P(A \text{ and } B)$

$\hat{y} = a + bx$ $\quad b = \frac{\sum(x - \bar{x})(y - \bar{y})}{\sum(x - \bar{x})^2}$

Copyright reserved