TOM NEWBY SCHOOL EXAMINATION

Subject	**Geography**	**Examiner**	**MISS M ALBERTYN**
Date	**June 2019**	**Total marks**	**50 ÷ 2 = 25**
Grade	**4**	**Duration**	**1½ hours**
		Moderator	**MRS M FOURIE**
Special instructions/ Equipment			

This Exam has been compiled using notes and information contained in the Tom Newby School book. The marking memorandum has been compiled accordingly. While alternative responses will be given due acknowledgement, the official memorandum will be considered a priority document to ensure uniformity of marking.

Name:	**Surname:**	**Class:**

Instructions:

1. This paper is made up of two sections:
   Section A: Questions (32 marks) and
   Section B: Mapwork (18 marks).
2. Write your answers on the question sheet.

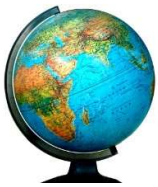

SECTION A: QUESTIONS [32]

1. Give 2 examples of service jobs. [2]
   _____ (1) _____ (1)

2. Complete the following sentences by filling in the correct words: [3]

   2.1 The sun rises in the a) _____ (½) and sets in the b) _____ (½).

   2.2 A key on a map is a list of a) _____ (1) with their b) _____(1).

   2.3 _____ (1) settlements have a low population density.

3. Read the list of jobs in the block below. [4]

Nurse	**Taxi driver**	**Tractor driver**	**Hairdresser**	**Baker**	**Plough fields**
Banker	**Cow milker**	**Car guard**	**Factory worker**		**Fruit picker**

Which of these jobs would normally be done on a farm?

_____

4. Look at the pictures below to complete the table. [5]

A.

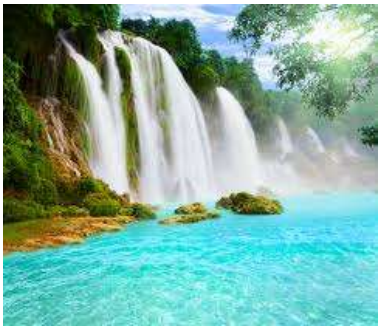

B.

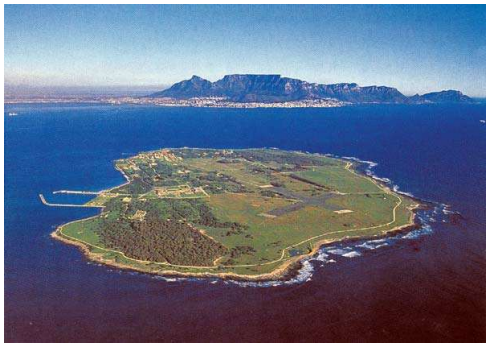

C.

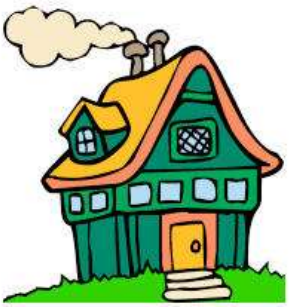

Picture	This is a picture of…	Natural or human-made
1.		
2.		
3.		

5.

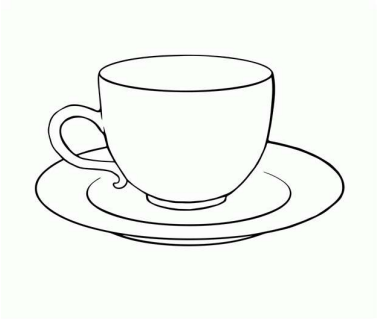

Below is a side view of a cup and saucer. Draw the plan view of the picture. [3]

6.

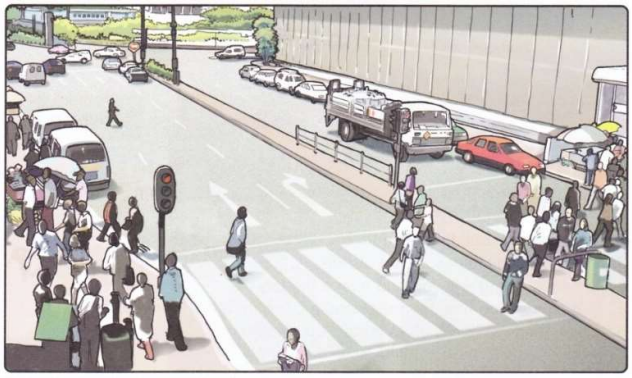

Look at the picture below carefully and answer the questions that follow. [6]

State whether the following statements are true or false. Write only the word **true** or **false.**

6.1 This is a picture of a village. _____ (1)
6.2 There are rubbish bins for people to use. _____ (1)
6.3 There are no taxis in this picture. _____(1)
6.4 This road has no pavements for the people to walk on. _____(1)
6.5 There is an arrow for cars that are turning to the right. _____(1)
6.6 The road is made of gravel. _____(1)

7. What do you call a settlement that is smaller than a town but bigger than a farm? (1)

_____

8.

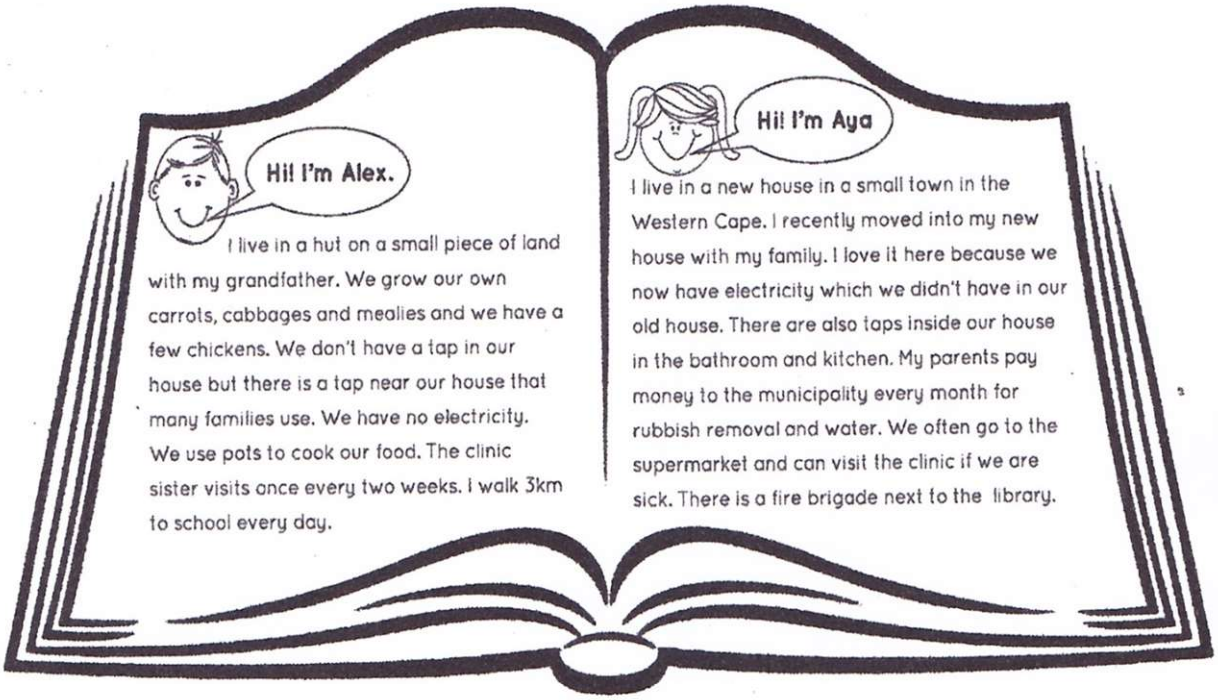

Read the stories below to find out how each of the children's basic needs is met. Complete the table. [8]

Hi! I'm Alex.

I live in a hut on a small piece of land with my grandfather. We grow our own carrots, cabbages and mealies and we have a few chickens. We don't have a tap in our house but there is a tap near our house that many families use. We have no electricity. We use pots to cook our food. The clinic sister visits once every two weeks. I walk 3km to school every day.

Hi! I'm Aya

I live in a new house in a small town in the Western Cape. I recently moved into my new house with my family. I love it here because we now have electricity which we didn't have in our old house. There are also taps inside our house in the bathroom and kitchen. My parents pay money to the municipality every month for rubbish removal and water. We often go to the supermarket and can visit the clinic if we are sick. There is a fire brigade next to the library.

Basic Need	Alex	Aya
Water		
Shelter		
Food		
Energy		

SECTION B: MAPWORK [18]

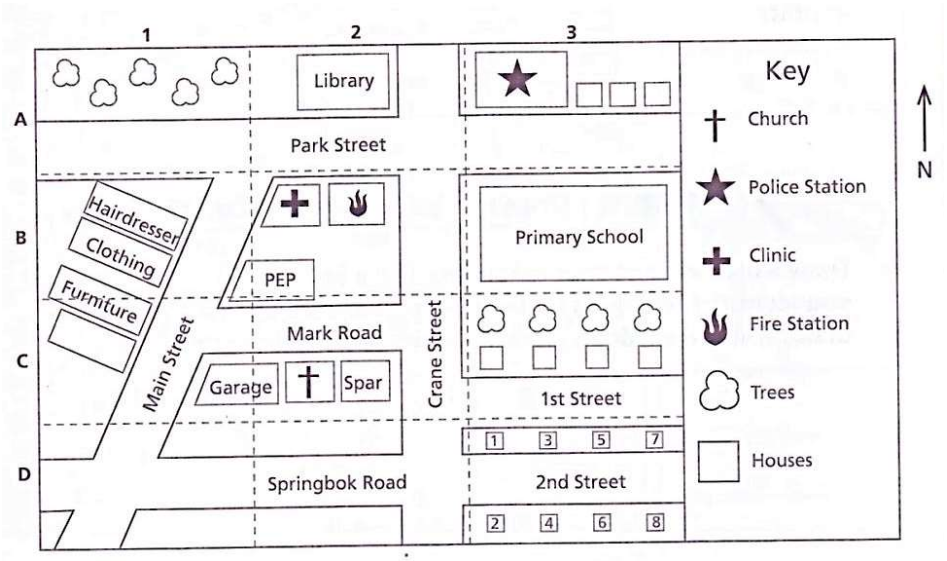

Use the grid map to answer the questions that follow.

9. Give the grid reference of the following: [3]

9.1 the church _____(1)

9.2 the police station _____(1)

9.3 the clinic _____(1)

10. What would you be buying if you went to the shop in B2? (1)

_____

11. What would you be doing if you went to the building in A2? (1)

_____

12. What landmark would you find in A3? (1)

_____

13. Name a natural landmark found in C3. (1)

_____

14. Use the 8 compass points. Imagine you are at the school. What direction is each of the following **from** you? (3)

14.1 the hairdresser _____

14.2 the Spar _____

14.3 the police station _____

15. Name the road that lies to the west of the garage.(1)

_____

16. Give clear directions from the church to the police station. Include at least one landmark on the way.(5)

_____

_____

_____

_____

_____

_____

17. Design a symbol for the following: [2]

17.1 the library(1)

17.2 the furniture store (1)

PLEASE CHECK YOUR ANSWERS CAREFULLY.

Grade 4 Geography Exam June 2019

Performance Analysis

(For teacher use only)

Name and Surname: _____ Class: _____

Section A (32)

Question Number	1	2	3	4	5	6	7	8
Possible Mark	2	3	4	5	3	6	1	8
Learner Mark								

Section B (18)

Question Number	9	10	11	12	13	14	15	16	17
Possible Mark	3	1	1	1	1	3	1	5	2
Learner Mark									