TOM NEWBY SCHOOL EXAMINATION

Subject	History	Examiner	Miss M Albertyn
Date	November 2019	Total marks	50
Session		Duration	1 hour
Grade	5	Moderator	Mrs M Fourie
Special instructions/ Equipment	▪ Read the questions carefully before answering. ▪ Check the mark allocation for each question. ▪ Answer all the questions on the question paper. ▪ Work neatly. ▪ Breathe, relax and best of luck! ▪ **Check your exam once you have finished.**		

This Exam has been compiled using notes and information contained in the Tom Newby School book. The marking memorandum has been compiled accordingly. While alternative responses will be given due acknowledgement, the official memorandum will be considered a priority document to ensure uniformity of marking.

Name:	Surname:	Class: 5

This paper is made up of two sections:
Section A (24 marks)
Section B (26 marks).

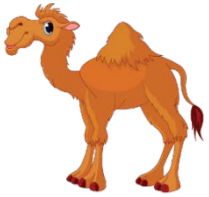

SECTION A: (24 marks)

QUESTION 1 **Short questions** **[10]**

1.1 What was the most important discovery made at Mapungubwe? (1)

_____

1.2 What was the object in 1.1 a symbol of? (1)

_____

1.3 What is Robben Island famous for? (1)

_____

1.4 What is Dr Robert Broom famous for? (2)

_____

_____

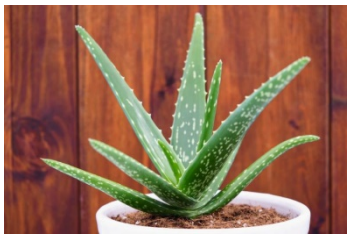

1.5 List 4 health problems that the aloe plant seen above can treat. (4)

a) _____
b) _____
c) _____
d) _____

1.6 What do they believe caused Little Foot's death? (1)

_____

QUESTION 2 **Match the columns** **[6]**

Match the letter from Column A with the correct number from Column B. Write only the correct number in the block below.

Column A	Column B
A. Flax	1. God of the moon, learning and wisdom
B. Mut	2. Statue made out of limestone
C. Thoth	3. Used to wrap up the bodies of the dead
D. Tutankhamen	4. Sky goddess
E. Osiris	5. The living image of Aten
F. Sphinx	6. God of fertility
	7. God of dogs and wolves

A.	B.	C.	D.	E.	F.

QUESTION 3 **True or false** **[8]**

State whether the following statements are true or false. If false, correct them.

3.1. In ancient Egypt, the rich people would leave their dead in the hot desert sun to dry out.

_____

_____

3.2 The Supreme Court of Appeal is situated in Bloemfontein.

_____

_____

3.3 Polokwane means ‘the place where the sun rises”.

_____

3.4 The Vredefort Dome is an example of a World Heritage site in South Africa.

_____

_____

3.5 A sarcophagus is an embalmed body wrapped in strips of clean linen cloth.

_____

_____

SECTION B: (26 marks)

QUESTION 4

4.

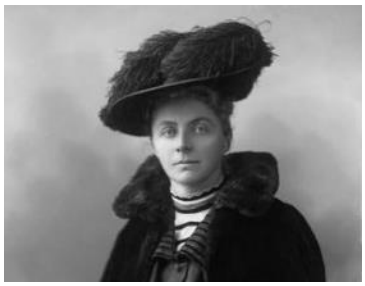

1 Examine the picture below and answer the questions that follow.

4.1.1 What was the name of this British lady? (1)

_____

4.1.2 What made her famous during the South African War? (2)

_____

_____

4.2 Compare the two provinces in the table below by writing the different metals found in each province. (2)

Province	Mineral mined
Gauteng Province	
North West Province	

4.

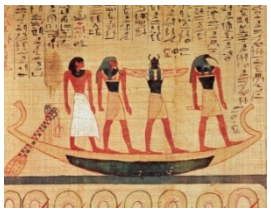

3 Egypt had a very strict social system. Arrange the following groups of people in the correct order, starting with the lowest level and ending with the highest level.

Scribes
Farmers
Nobility
Slaves
Artists and craftsmen

(5)

4.

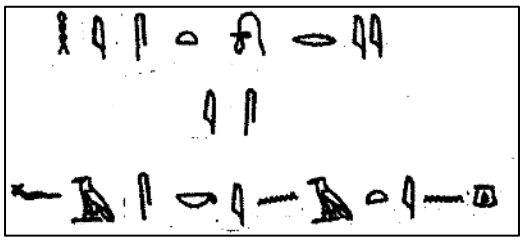

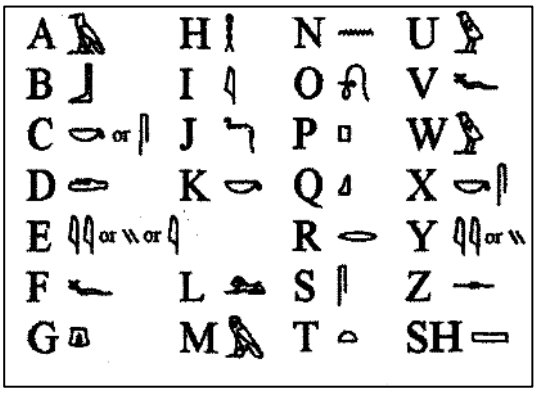

4 Use the English translation of the Egyptian alphabet to decode the message written below. (3)

4.5 Do you think it was fair that only priests and Pharaohs were allowed to enter the temples of ancient Egypt? Justify your answer. (2)

4.6 King Tutankhamen was 19 when he died. People believe he died from either malaria or a broken leg. Give a reason why you think he died from one of these conditions. (1)

4.7 In your opinion, do you think mummification was a good way to bury the dead? Give a reason why you say so. (1)

4.8 Fill in the missing steps of ancient Egyptian papyrus making. (2)

Step 1

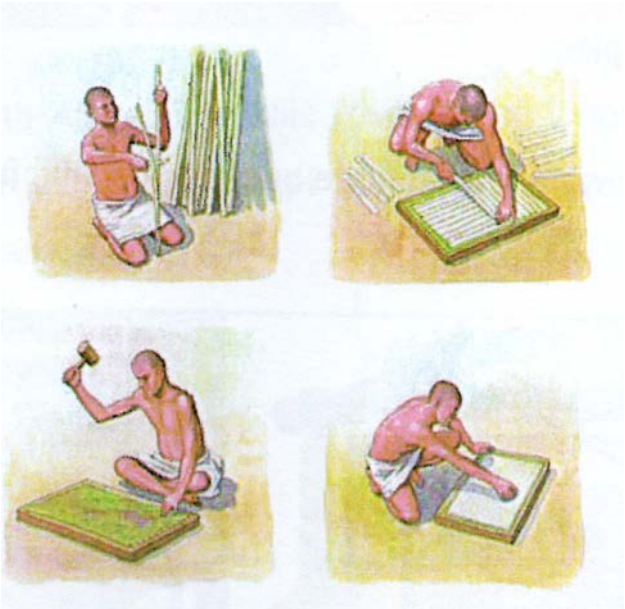

Step 2

Step 3

Step 4

Step 1: The Egyptians cut the fibrous papyrus stems into strips.

Step 2:

_____

_____

Step 3:

_____

_____

Step 4: The dried papyrus formed a stiff parchment which could be written on.

4.

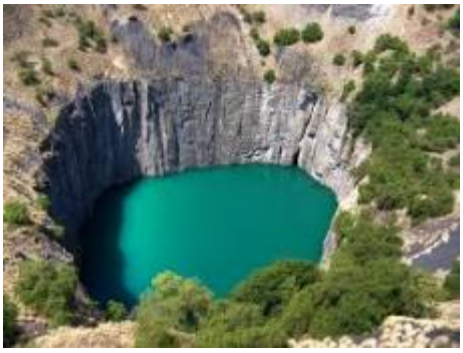

9 Examine the picture below and answer the questions that follow.

4.9.1 What is the name of this World Heritage Site? (1)

_____

4.9.2 What caused this place to have significant historical value? (1)

_____

QUESTION 5 **Paragraph** **[5]**

Write a paragraph about Francis Baard, explaining why she is important in South Africa's history. Include at least 5 facts.

_____

_____

_____

_____

_____

_____

Rubric for paragraph writing

0-1	Did not answer question
2-3	Less than 4 facts given
4-5	Explanation outstanding, 4 to 5 facts given

Total: 50

Grade 5 History Exam November 2019
Performance analysis
(For teacher use only)

Section A (24)

Question Number	1	2	3
Possible Mark	10	6	8
Learner Mark			

Section B (26)

Question Number	4.1.1	4.1.2	4.2	4.3	4.4	4.5	4.6	4.7
Possible Mark	1	2	2	5	3	2	1	1
Learner Mark								

Question Number	4.8	4.9	5
Possible Mark	2	2	5
Learner Mark			