EKURHULENI NORTH DISTRICT

November Examination

4 November 2019

LIFESKILLS

PSW

Grade 6

Marks: 60 Duration: 1 hour

Name: _____ Class: _____

Total: _____

INSTRUCTIONS

1. Answer all the questions with a blue pen.
2. Write neatly.
3. Read the questions carefully before you write your answer.

	SECTION A				SECTION B		SECTION C	
Bloom's	**L**	**M**	**L**	**L**	**M**	**M**	**H**	**Total**
Question	**1**	**2**	**3**	**4**	**5**	**6**	**7**	
Awarded								
Mark	**11**	**5**	**8**	**5**	**14**	**8**	**9**	**60**

SECTION A:

Question 1:

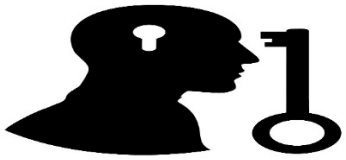

Definitions

Match the definitions is Column B to the terms in Column A. Write the correct **letter** in the column provided at the bottom.

COLUMN A	COLUMN B
1.1 Ubuntu	a. Protection of a natural habitat.
1.2 democracy	b. A small creature that lives inside another creature.
1.3 animal welfare	c. A government system where all people can choose their own representatives.
1.4 bacteria	d. Pain that is caused by an illness.
1.5 conservation	e. General health and safety of animals.
1.6 gender	f. Discriminating behaviour towards people based on their gender.
1.7 sexism	g. Our humanity can only be determined by our compassion.
1.8 antivenom	h. Small living germs that can penetrate the body.
1.9 symptom	i. To mistreat someone regularly.
1.10 parasite	j. Medicine to treat a snakebite.
1.11 reconciliation	k. Male or female.
	l. Substance in food that keeps the body healthy.
	m. To help people who argued to become friends again.

1.1	1.2	1.3	1.4	1.5	1.6	1.7	1.8	1.9	1.10	1.11

[___/11]

Question 2:

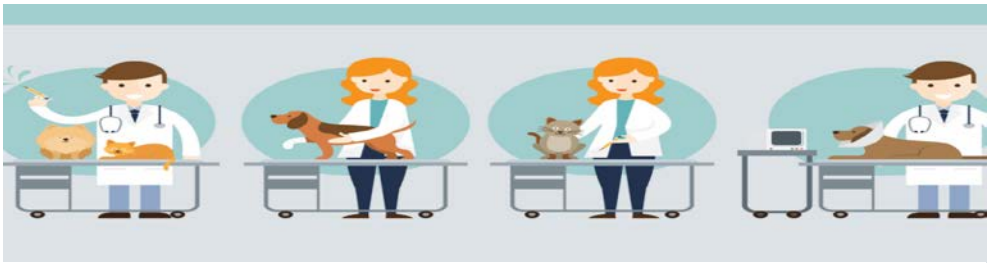

Caring for animals

2.1 People who are concerned about animal welfare admit that there are 5 freedoms that animals deserve. Name these 5 freedoms:

a) _____

b) _____

c) _____

d) _____

e) _____

[___/5]

Question 3: Caring for people

Use the word bank to complete the following statements:

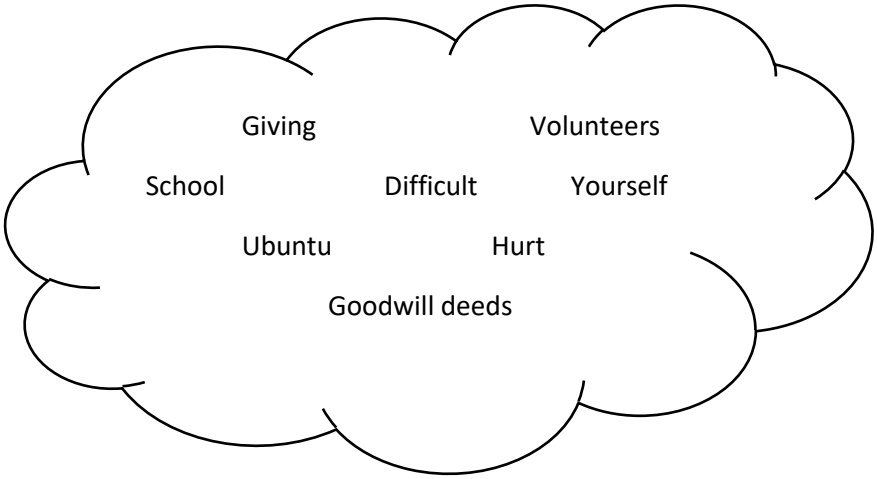

3.1 _____ is an African idea that states that our humanity can only be determined by our compassion.

3.2 _____ are people who help others without compensation.

3.3 _____ makes a difference to how you feel.

3.4 By _____ to others in need, you also help _____.

3.5 You can do volunteer work at your _____.

3.6 There is always a way to talk about a _____ topic without

_____ someone's feelings. **[____/8]**

Question 4: Basic First Aid

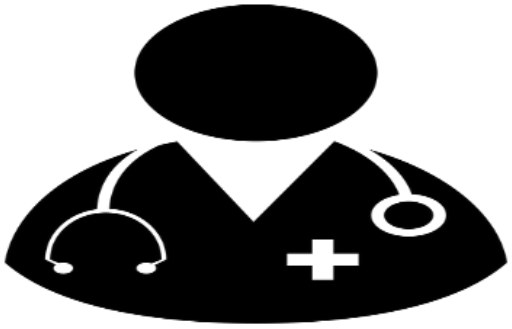

Complete the following statements by circling the correct answer:

4.1 If you can apply basic first aid, it can help you to…

a) become a doctor

b) make someone laugh

c) save someone's life in an emergency

d) feel important

4.2 If someone sustains a serious burn wound, let water run over it for approximately…

a) 20 minutes
b) 30 minutes
c) 10 minutes
d) 5 minutes

4.3 A bruise is a …that is caused by falling or bumping yourself.

a) blue mark on the skin

b) injury to the soft tissue

c) muscle that was injured

d) skin that was scraped off

4.4 When someone is bitten by a snake, you are not allowed to…

a) try to suck out the venom

b) let the person sit still

c) try to calm the person

d) take the person to the hospital

4.5 If a person is unconscious, roll them over on their back and place them in the…

a) Health position

b) Choke position

c) Recovery position

d) Lying down position **[___/5]**

TOTAL SECTION A: 29 Marks

SECTION B:

Question 5: Nation building

5.1 What does Nkosi Sikelel' iAfrica mean

_____ (1)

5.2 What is the Afrikaans part in our National Anthem called?

_____ (1)

5.

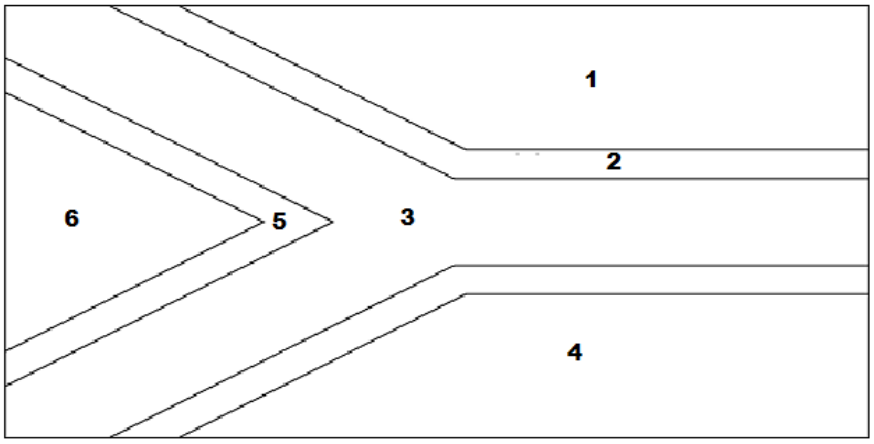

3 Look at the South African flag, then write down the correct colour for each number:

1. _____

2. _____

3. _____

4. _____

5. _____

6. _____ (6)

5.

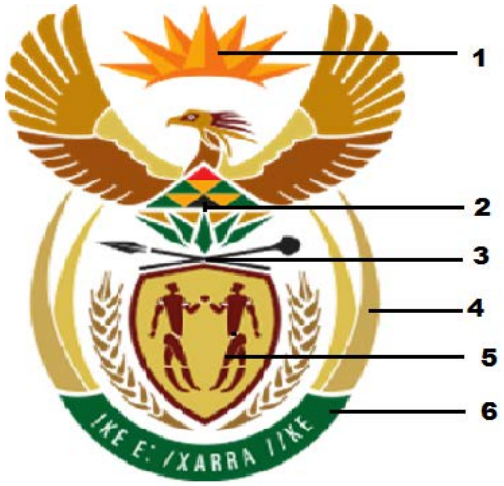

2 Study the coat of arms of South Africa. Name the different parts and what they symbolise.

1. _____

2. _____

3. _____

4. _____

5. _____

6. _____ (6)

Question 6: Cultural heritage

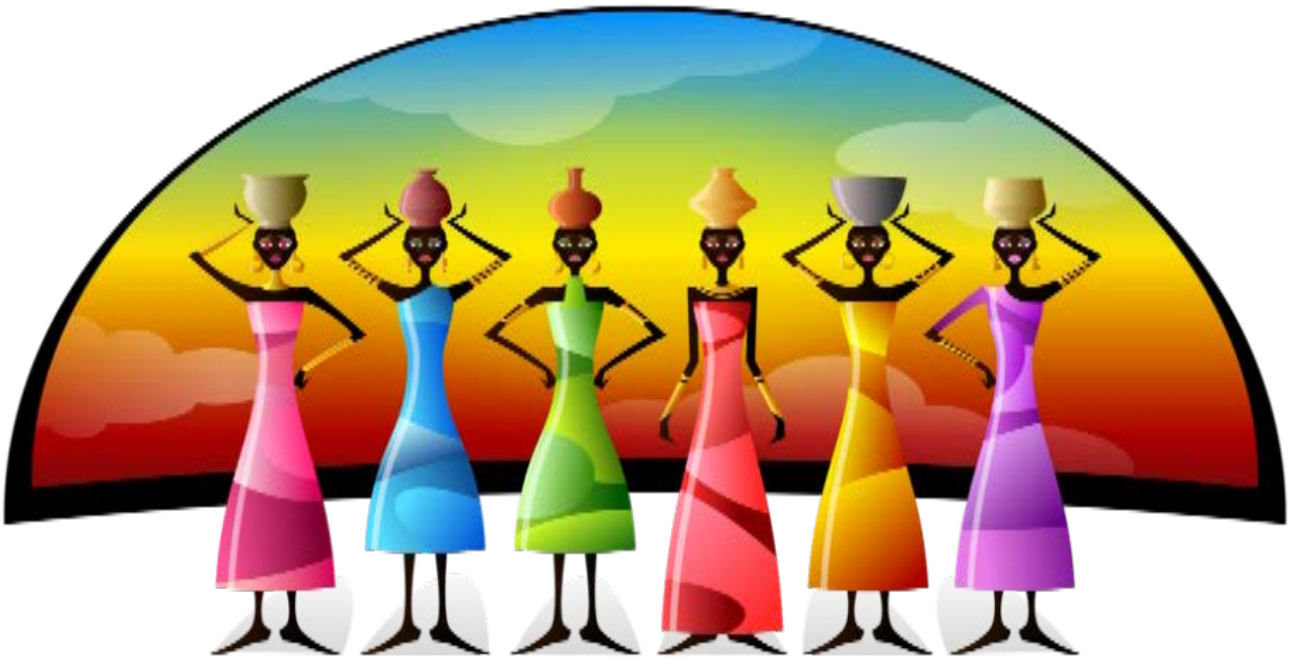

Give the date for each of these public holidays. Also describe why these days are celebrated.

6.1 Heritage Day

_____

_____ (2)

6.2 Youth Day

_____

_____ (2)

6.3 Human Rights Day

_____

_____ (2)

6.4 Women's Day

_____

_____ (2)

[___/8]

TOTAL SECTION B: 22 Marks

SECTION C:

Question 7: Case study

Use the case study to answer the questions that follow:

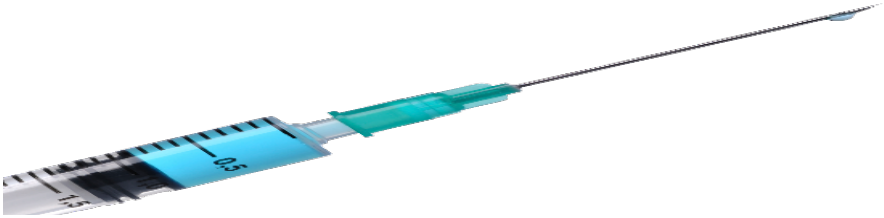

For as long as Peter can remember, they have gone to Margate for their holidays. But for this school holiday, they are going on a brand-new adventure. A holiday in Kosi Bay! Peter is not exactly sure where it is located, but he overheard his father saying something about the far north of KwaZulu Natal. It was a fun-filled holiday, filled with new experiences that they will never forget.

But once they returned home, they all started to feel sick. When they visited the doctor, he diagnosed them with malaria. (Adapted from Platinum Life skills Grade 6)

8.1 Which insect causes malaria?

_____ (1)

8.2 How does malaria spread?

_____

_____ (2)

8.3 Which **three** areas in South Africa are malaria areas?

_____

_____

_____ (3)

8.4 Name **two** cheap and easy ways that the people who live in malaria areas protect themselves from malaria.

_____

_____ (2)

8.5 Why is there a lesser risk for contracting malaria if there are no water puddles or buckets of water standing around?

_____

_____ (1)

[___/9]

TOTAL SECTION C: 9 Marks

GRAND TOTAL: 60 Marks